Maths 1st Answer Key

Unit 2 Page	Instructions	Answers
35	Take the challenge	6, 5, 12
35	Count the cupcakes in each bag. Count them to find the total.	6
36	Add to make the total. Write in letters and numbers.	3: one 1, two 2, three 3 5: two 2, three 3, five 5 6: two 2, four 4, six 6
37	Read, draw, count and write.	2 plus 2 is 4 1 plus 3 is 4 6 plus 4 is 10 1 plus 5 is 6 4 plus 6 is 10
38	Count and write. Then do the math.	1 2 1 2 3 4 5 6 — 2 + 6 = 8 1 2 3 4 1 2 3 4 — 4 + 4 = 8 1 2 3 4 5 6 7 8 — 0 + 8 = 8 1 2 3 1 2 3 4 5 — 3 + 5 = 8 1 2 3 4 5 1 2 3 — 5 + 3 = 8
39	Count and write. Then do the math.	1 1 2 3 4 5 — 1 + 5 = 6 1 2 3 4 1 2 3 — 4 + 3 = 7 1 2 1 2 3 — 2 + 3 = 5 1 2 3 1 2 3 4 5 6 — 3 + 6 = 9 1 2 3 4 5 1 — 5 + 1 = 6
39	Draw chocolate chips on the cookies to illustrate the operations.	a) 8 b) 6 c) 4 d) 6

Maths 1st Answer Key

Page	Instructions	Answers
40	Read and colour.	5 6 a) 3 d) 8 b) 4 e) 10 c) 5 f) 7
41	Read and use the number line to find the answer.	7
41	Use the number lines to answer these math questions.	a) 4 d) 8 b) 6 e) 8 c) 9 f) 9
42	Look and draw lines to join each bee to the flower with the correct answer.	1 + 3 = 4 1 + 1 = 2 6 + 3 = 9 7 + 1 = 8 2 + 5 = 7 4 + 2 = 6
42	Find the missing numbers.	2 3 1 4 2 4
43	Read and complete the math statements. Then find the operations in the puzzle.	a) nine e) five b) nine f) nine c) one g) four d) six h) eight

Line 1	4	+	2	=	6
Line 2	3	+	2	=	5
Line 3	1	+	3	=	4
Line 4	1	+	8	=	9
Line 5	6	+	3	=	9
Line 6	3	+	6	=	9
Line 7	7	+	1	=	8
Line 8	0	+	1	=	1

44	Read and match the words with the definitions. Then number the pictures.	plus – It is a math symbol that means… equals – It is a math symbol that shows… total – It is the result of… do the math – make calculations sign – It is a symbols and it has… illustrate – to exemplify a math or word… 23 21 24 22 19 20

Maths 1st Answer Key

Page	Instructions	Answers
45	Take the challenge	1) 5 2) 2
45	Read and look. Then answer the questions.	3 pandas 2 pandas 3 – 1 is 2 3 – 1 = 2
46	Read and look. Then count and complete the math statements.	a) 5 b) 2 c) 6 d) 1 e) 6 f) 7
47	Read and look. Then count and cross out the balloons that you take away.	a) 4 b) 5 c) 6 d) 3 e) 0
48	Read and colour.	3 less than 8 is 5.
48	Use the number track to find the answer.	a) 5 b) 6 c) 6 d) 2 e) 1 f) 7
48	Now count on a number line.	5 less than 8 is 3.
49	Read, count back and draw the jumps you make.	a) 3 b) 0 c) 7 d) 5 e) 6 f) 4
49	Read and illustrate the solution to the word problem using the number line.	4 – 2 = 2
50	Look and cross out to match the subtractions and write the answers.	a) 5 b) 2 c) 5 d) 6 e) 3 f) 4 g) 0 h) 3
51	Read and complete. Then compare the images and find the difference.	There are 6 pencils in the orange box. There are 4 pencils in the yellow box. 6 – 4 = 2

Maths 1st Answer Key

Page	Instructions	Answers
51-52	Write how many pencils are in each box. Then answer the question below.	7 – 4 = 3 8 – 2 = 6 6 – 5 = 1 Note: get students identifying the change they have to make for the answer. There are by is: There is one more in the orange box. 5 – 3 = 2
52	Write how many pencils are in each box. Then answer the question below.	6 – 3 = 3 4 – 1 = 3 7 – 5 = 2
53	Find the difference between the numbers of jelly beans in each row.	a) 6 b) 3 c) 1 d) 6
54	Read and match the words with the definitions. Then number the pictures.	be left – It is something nobody used. minus – It is the word you say when… subtract – action of taking away… take away – It's a way to say minus or… number line – It is a line with numbers… difference – It is the result you get when…
55	Take the challenge	7 5
55	Use the number lines to help you add and subtract.	3, 6
55	Use the number line to answer these.	a) 10 d) 1 g) 10 b) 2 e) 9 h) 7 c) 4 f) 8 i) 1
56	Use the number line to answer these.	7, 6, 8, 4, 3
57	Use the trios to complete these additions and subtractions.	a) 8 + 1 = 9 1 + 8 = 9 9 - 8 = 1 9 - 1 = 8

Maths 1st Answer Key

Page	Instructions	Answers
		b) 3 + 1 = 4 1 + 3 = 4 4 - 1 = 3 4 - 3 = 1 c) 6 + 2 = 8 2 + 6 = 8 8 - 6 = 2 8 - 2 = 6
57	Complete these additions and subtractions. Then write the trios.	a 4 5 5 4 9,5,4 b 3 3 4 3 7,4,3
58	Colour to match additions and subtractions from the same trio.	7 – 3 = 4 3 + 4 = 7 6 – 5 = 1 1 + 5 = 6 6 – 1 = 5 5 + 1 = 6 7 – 4 = 3 4 + 3 = 7
58	Complete the number chain.	4 5 6 4 5 6 3 2 2 6 8
59	Colour the fish you need to complete these additions and subtractions.	7 9 9 6 4 7
60	Write the missing numbers.	6 – 4 = 2 6 – 2 = 4 4 + 2 = 6 2 + 4 = 6 9 – 1 = 8 9 – 8 = 1 8 + 1 = 9 1 + 8 = 9 10 – 5 = 5 10 – 5 = 5 5 + 5 = 10 5 + 5 = 10
60	Read, look and write the missing number.	6, 8, 4 9, 7, 3

Maths 1st Answer Key

Page	*Instructions*	*Answers*
61	Write the missing numbers.	

5	+	3	=	8		3	+	2	=	5		6	+	2	=	8								
		+		+		+						=				+								
		3		1	+	4	=	5				2		2	+	2	=	4						
		=		=		=		+				+				=		+						
		6		9		7		1	+	3	=	4				10		3						
								=										=						
2	+	1	=	3				6	+	2	=	8						7						
				+				+				+												
1	+	1	=	2				3				1	+	5	=	6								
				=				=				=												
				5	+	4	=	9				9	+	1	=	10								

61 Write the missing numbers.

6	-	1	=	5					8	-	4	=	4		9									
				-					-		-		-		-									
				1	-	1	=	0	1		2		3	-	1	=	2							
				=					=		=		=		=		-							
9	-	5	=	4	-	2	=	2	7		2		1		8		0							
-								-	-						-		=							
3	-	2	=	1				1	6	-	5	=	1		5		2							
=								=	=						=									
6	-	3	=	3				1	-	1	=	0			3									

Maths 1st Answer Key

Page	Instructions	Answers
62	Write the missing numbers.	

9	-	3	=	6						6	-	5	=	1										
				+										+										
				1										3										1
				=										=										=
				7	-	5	=			2				4	-	3	=	1						8
				+						+								+						-
2	+	1	=	3						4		5		8			6	+	3	=				9
				=						=		-		+					=					
5	+	5	=	10						6	-	4	=	2					4					
		-										=		=										
		3					7	-	6	=	1			10	-	5	=	5						
		=																						
		2	+	7	=	9								5	-	2	=	3						5
				+										=										=
				3	+	5	=	8						3										5
				=				-						+										+
				10				6	-	4	=	2				10	-	10	=	0				
								=				+						=						
5	+	4	=	9	-	7	=	2				7				9	-	4	=	5				
				-								=						+		+				
		5	+	3	=	8						9	-	3	=	6				3				
				=																=				
				6	+	2	=	8								10	-	2	=	8				

63 Read and match the words with the definitions.
Then number the pictures.

trio – It is a groups of three…
set – a group pf similar…
check – to look and tell that something…
complete – to finish doing…
number chain – It is a line of numbers.
puzzle – a game – you have to discover…

33	35	32
36	31	34